Question 1:

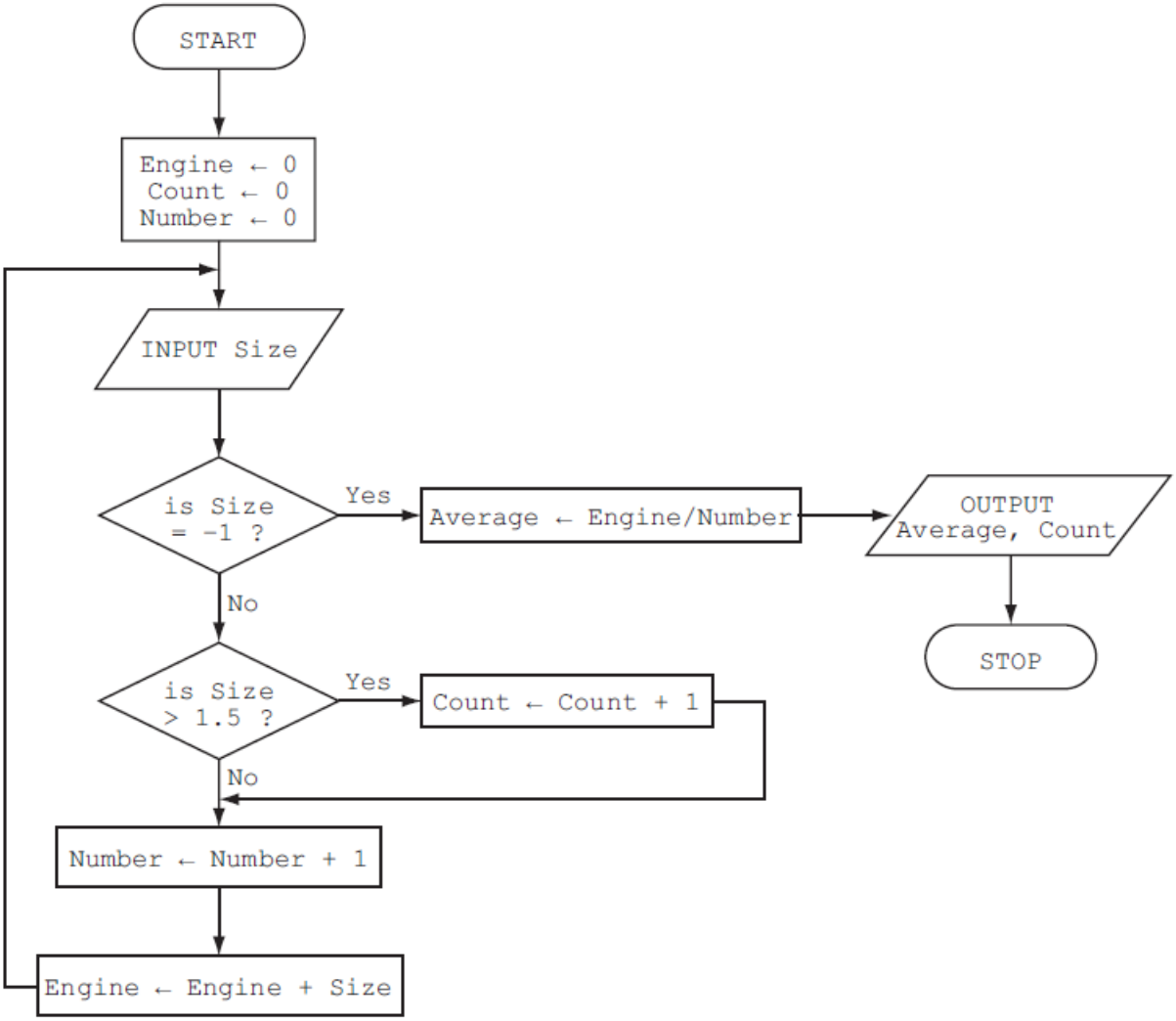

The flowchart inputs the size of a number of car engines; a value of –1 stops the input.

This information is output: *average engine size* and *number of engines with size > 1.5*

Complete the trace table for the input data.

1.8, 2.0, 1.0, 1.3, 1.0, 2.5, 2.0, 1.3, 1.8, 1.3, –1

Engine	Count	Number	Size	Average	OUTPUT

Question 1: Solution

Engine	Count	Number	Size	Average	OUTPUT
0	0	0	1.8		
1.8	1	1	2.0		
3.8	2	2	1.0		
4.8		3	1.3		
6.1		4	1.0		
7.1		5	2.5		
9.6	3	6	2.0		
11.6	4	7	1.3		
12.9		8	1.8		
14.7	5	9	1.3		
16.0		10	–1		
				1.6	
					1.6, 5

Question 02:

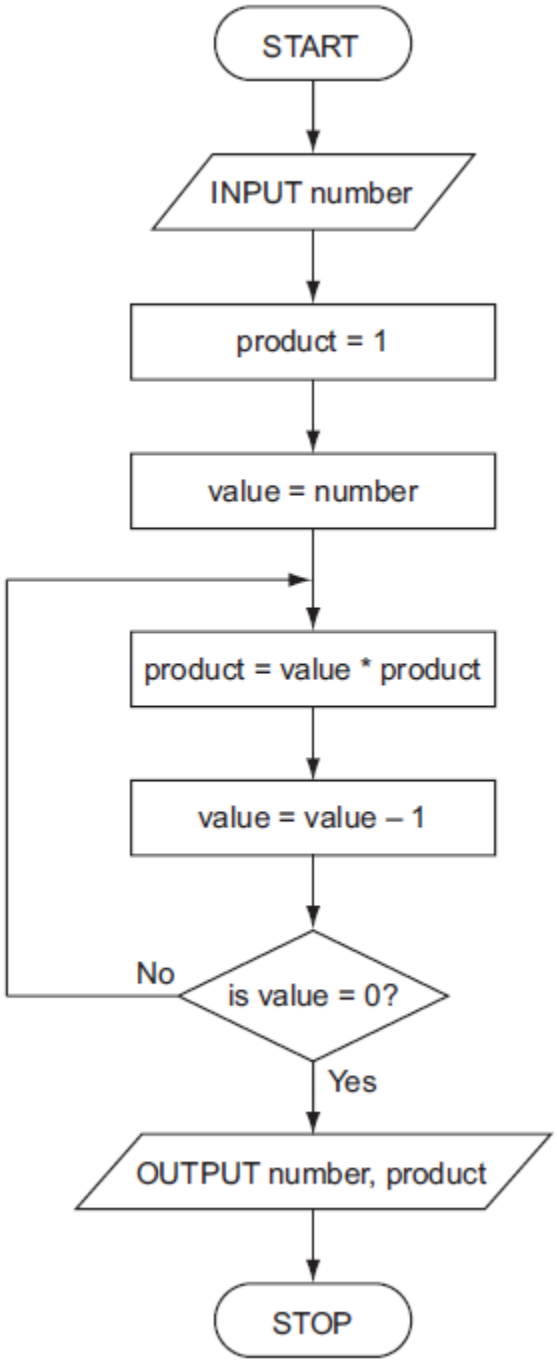

Study the following flowchart very carefully.

Complete the trace table for the **input value of 5**:

number	product	value	OUTPUT

Question 02: Solution

number	product	value	OUTPUT
5	1	5	
(5)	5	4	
(5)	20	3	
(5)	60	2	
(5)	120	1	
(5)	(120)	0	
			5, 120

Question 03:

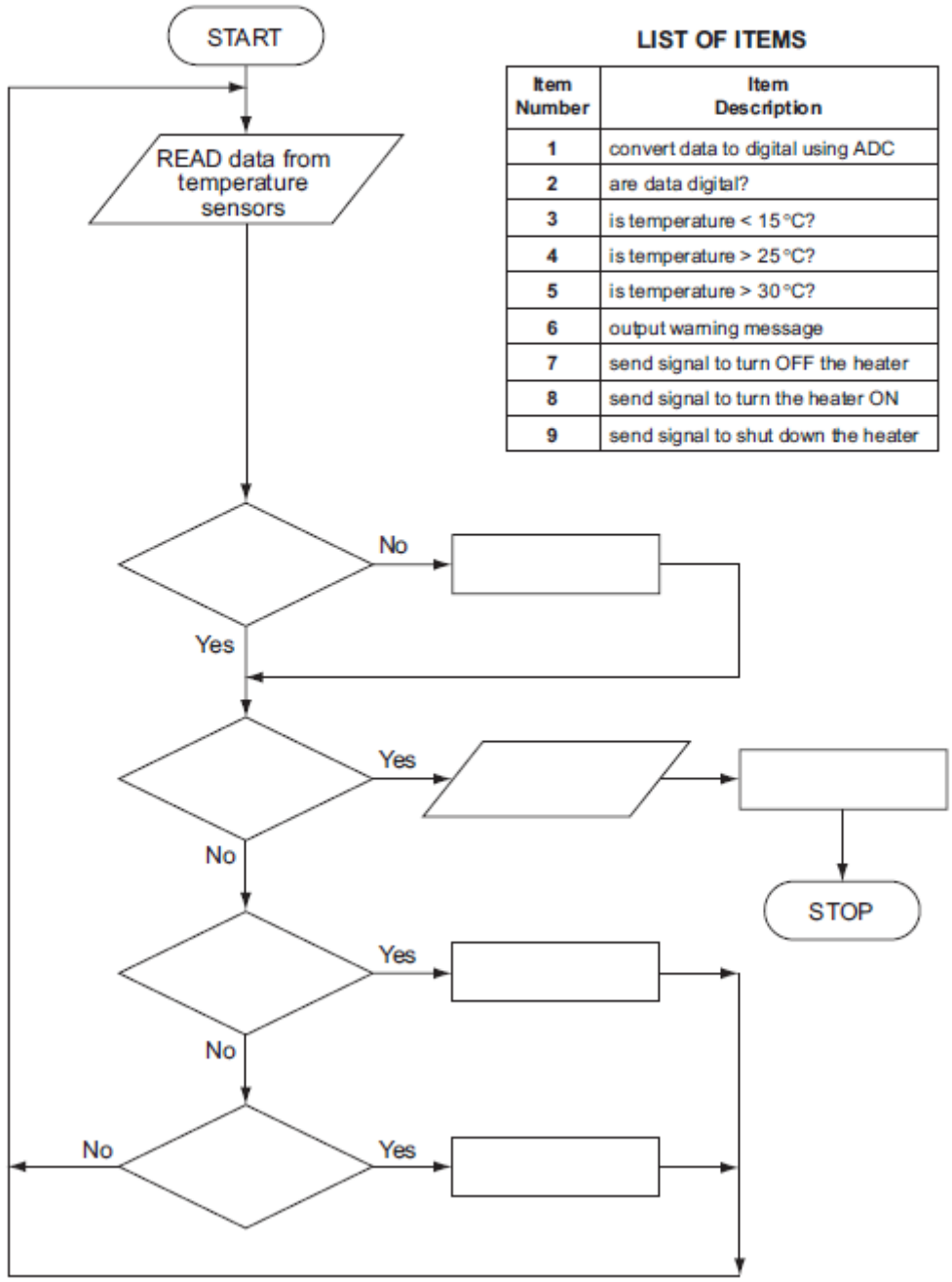

A heating system is being controlled by sensors and a computer. The temperature must be kept between 15°C and 25°C. If 30°C is exceeded a warning message is generated and the system shuts down.

A flowchart of the process is shown below. Some of the items are missing.

Complete the flowchart, **using item number only**, from the list of items given.

LIST OF ITEMS

Item Number	Item Description
1	convert data to digital using ADC
2	are data digital?
3	is temperature < 15 °C?
4	is temperature > 25 °C?
5	is temperature > 30 °C?
6	output warning message
7	send signal to turn OFF the heater
8	send signal to turn the heater ON
9	send signal to shut down the heater

Question 03: Solution

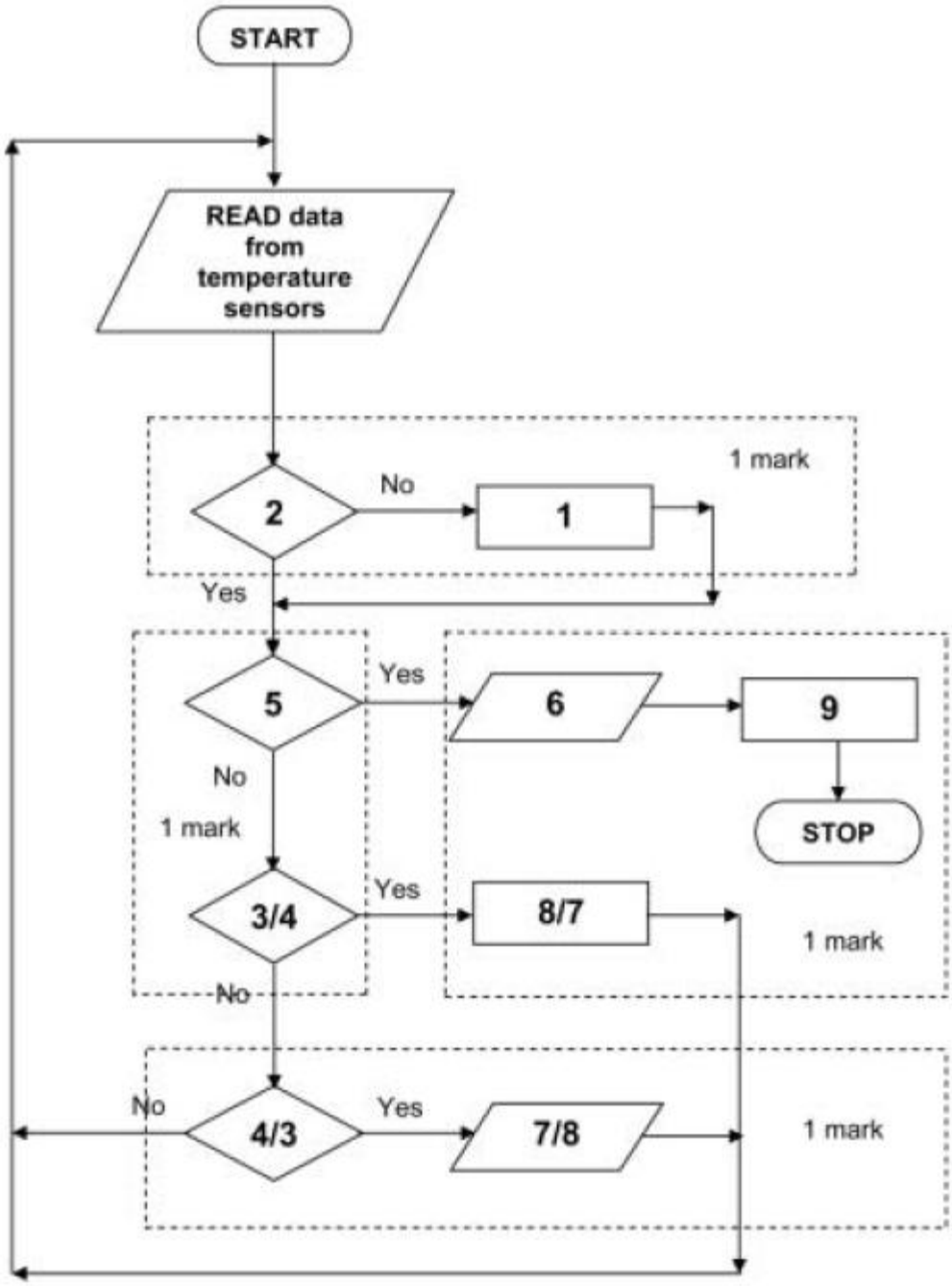

(3 and 8 AND 4 and 7 MUST be marked in PAIRS)
(accept the phrases)

Question 04:

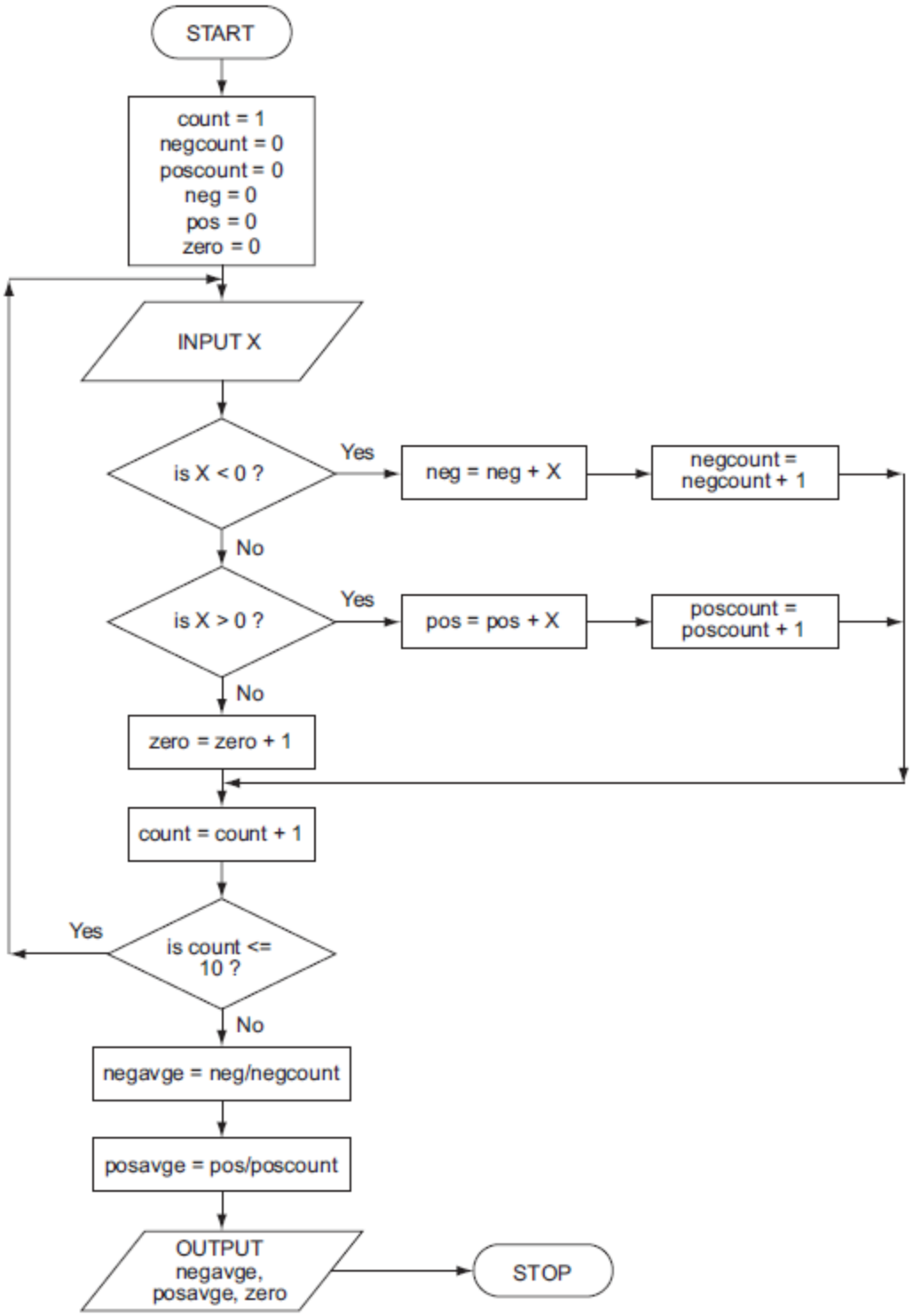

Study the following flowchart.

Complete the trace table for the flowchart using the following data:

0, 3, 5, 6, -4, -1, 0, 0, -4, 10

negcount	poscount	neg	pos	zero	count	X	negavge	posavge

Question 04: Solution

(NOTES: Additional 0s in any column (UNLESS THEY ARE JUST THE REPEAT OF 0 VALUES) lose the mark for that column

If columns 1 to 7 are wrong there can be one mark for initialisation (0 0 0 0 0 1) and a mark for the correct output -3, 6).

negcount	poscount	neg	pos	zero	count	X	negavge	posavge
0	0	0	0	0	1			
				1	2	0		
	1		3		3	3		
	2		8		4	5		
	3		14		5	6		
1		–4			6	–4		
2		-5			7	–1		
				2	8	0		
				3	9	0		
3		–9			10	–4		
	4		24		11	10		
							–3	6

< - - - - - - 1 mark - - - - - > 1 mark 1 mark 1 mark <- - - -1 mark - - - -> < - - - - - 1 mark - - - - >

[6]

Question 05:

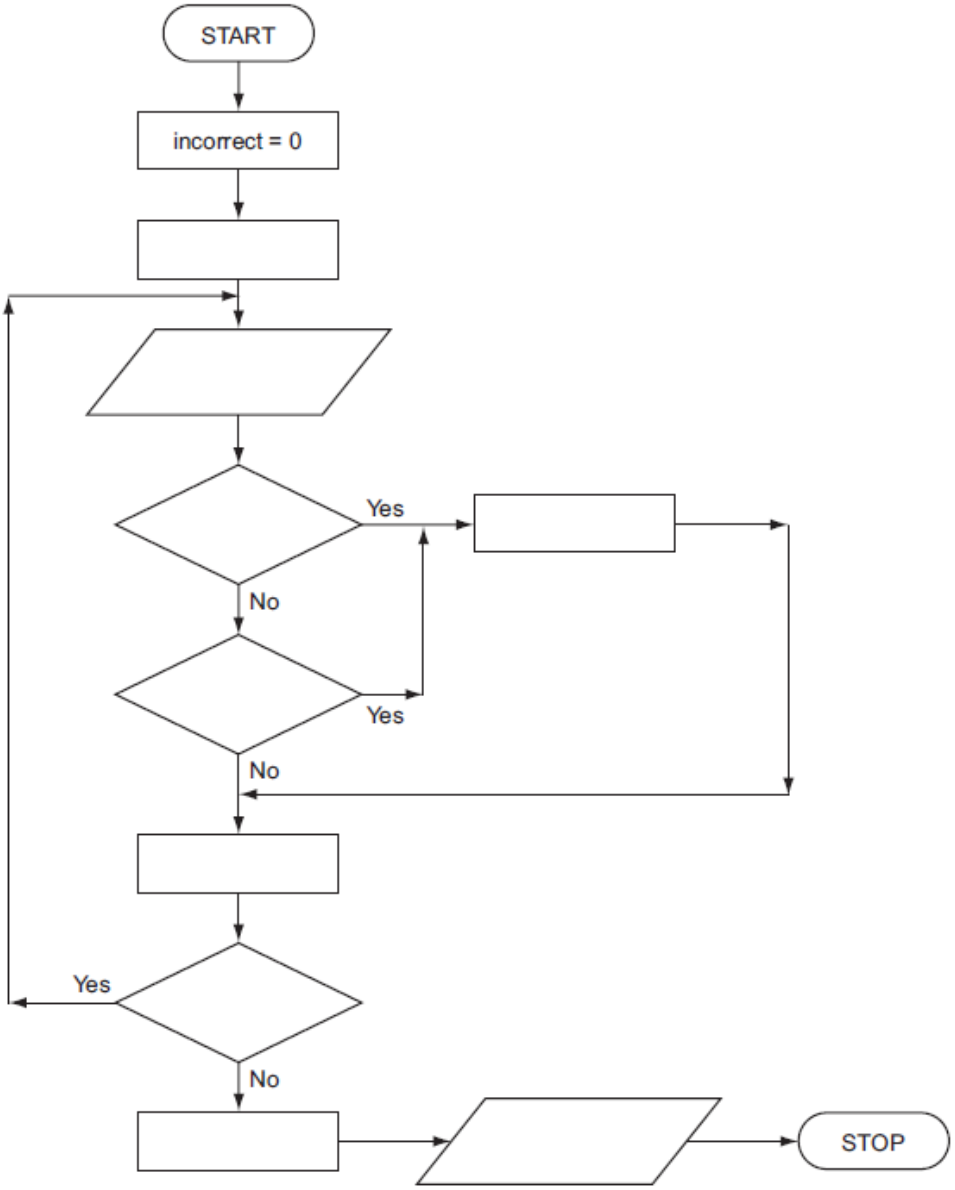

An algorithm has been written to check that code numbers are valid on input. They must be in the range 1000 to 9999.

Five hundred codes are being entered and the percentage of entered codes which are incorrect is output.

There is a flowchart on the opposite page. It has some statements missing.

Complete the flowchart. Use statement numbers only, chosen from the list below.

statement number	statement
1	Incorrect = Incorrect + 1
2	INPUT Code
3	is Number <= 500 ?
4	is Code < 1000 ?
5	is Code > 9999 ?
6	Number = 1
7	Number = Number + 1
8	OUTPUT Percent
9	Percent = Incorrect / 5

START
incorrect = 0
Yes
No
Yes
No
Yes
No
STOP

Question 05: Solution

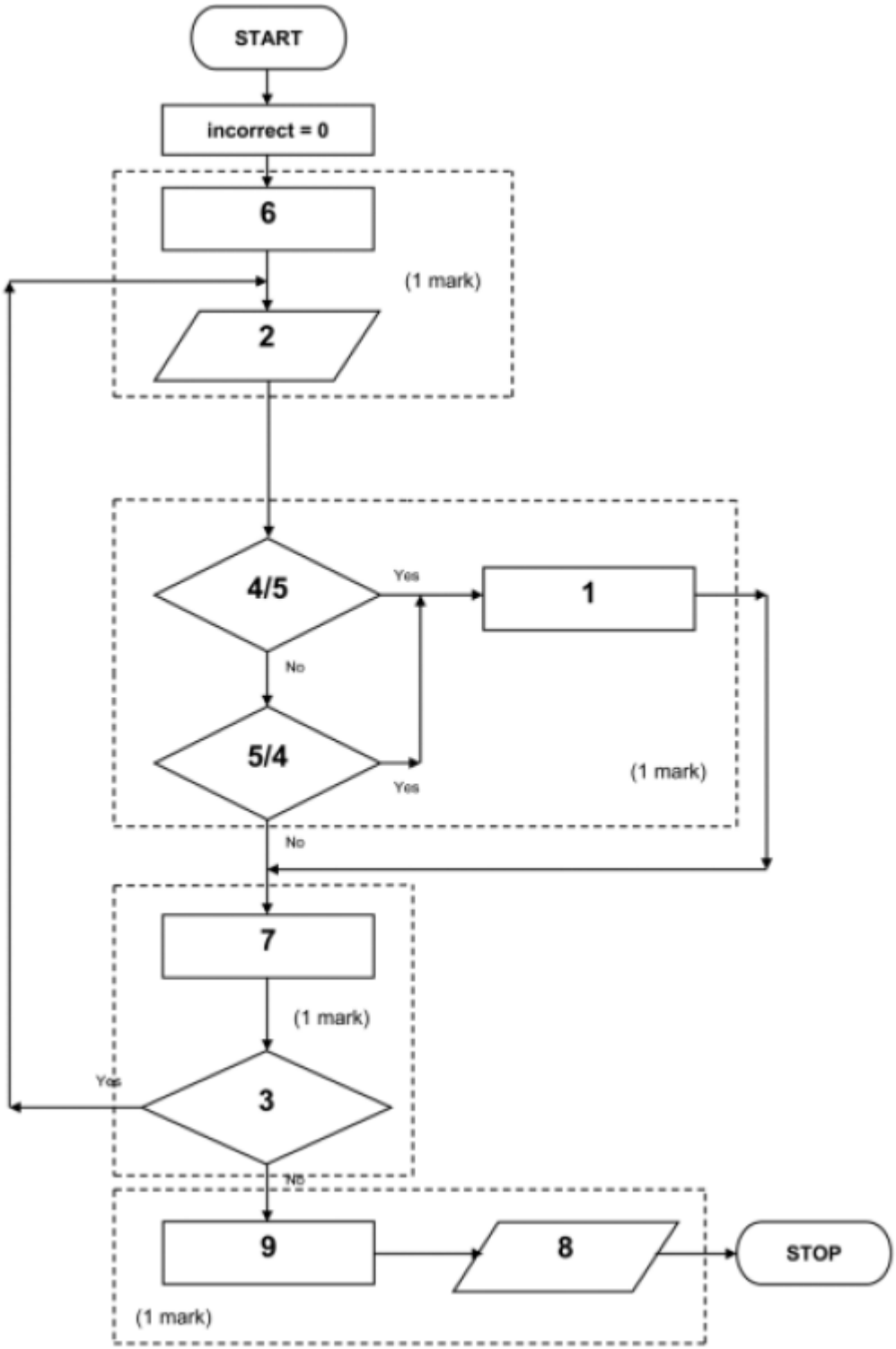

Question 6:

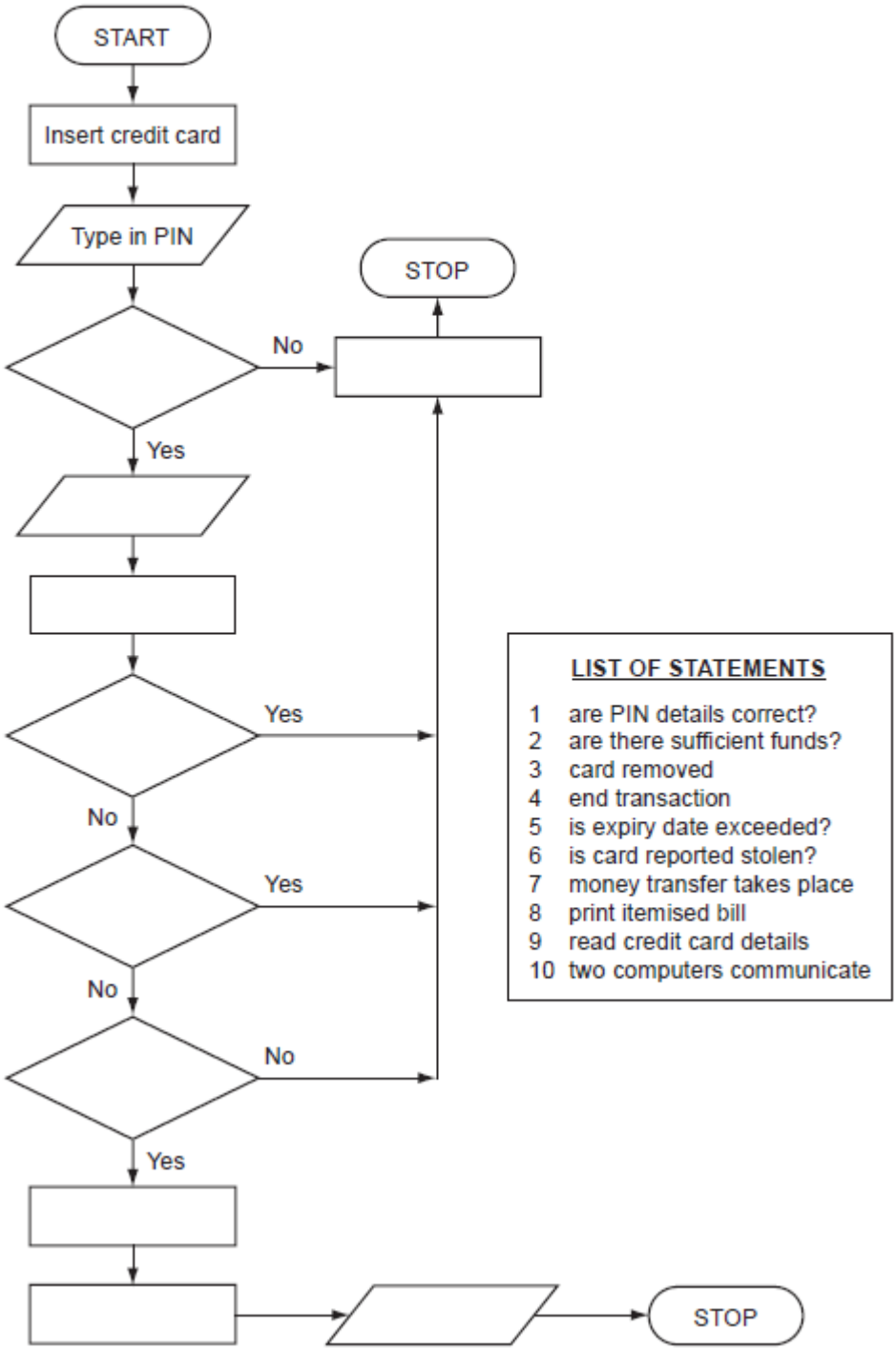

The following flowchart shows what happens when a customer uses a credit card to pay for goods at a supermarket. Ten of the boxes are blank.

Using the items from the list, insert the **ten** missing statements using the appropriate number only. Each statement may be used once only.

LIST OF STATEMENTS

1 are PIN details correct?
2 are there sufficient funds?
3 card removed
4 end transaction
5 is expiry date exceeded?
6 is card reported stolen?
7 money transfer takes place
8 print itemised bill
9 read credit card details
10 two computers communicate

Question 06: Solution

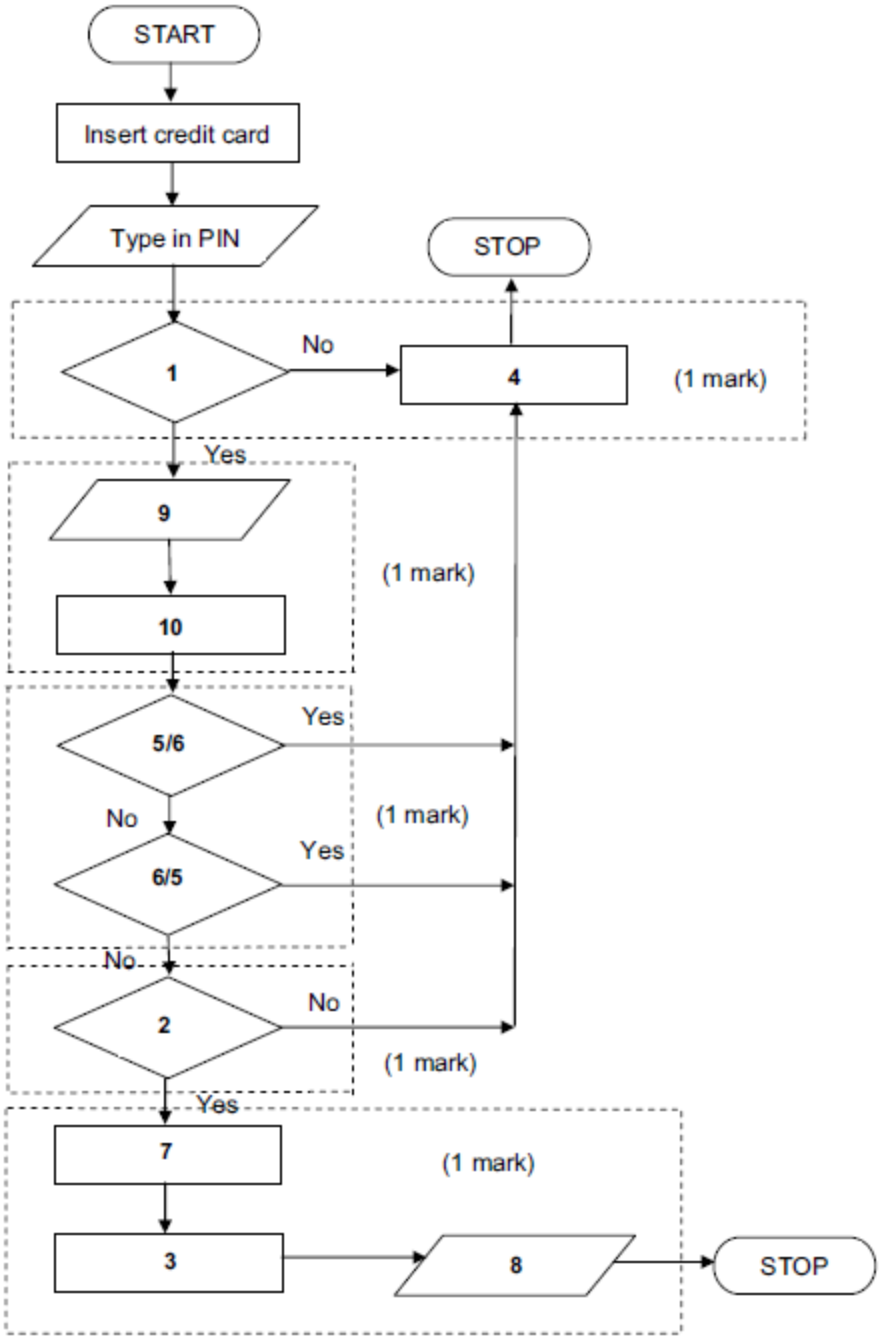

Question 07:

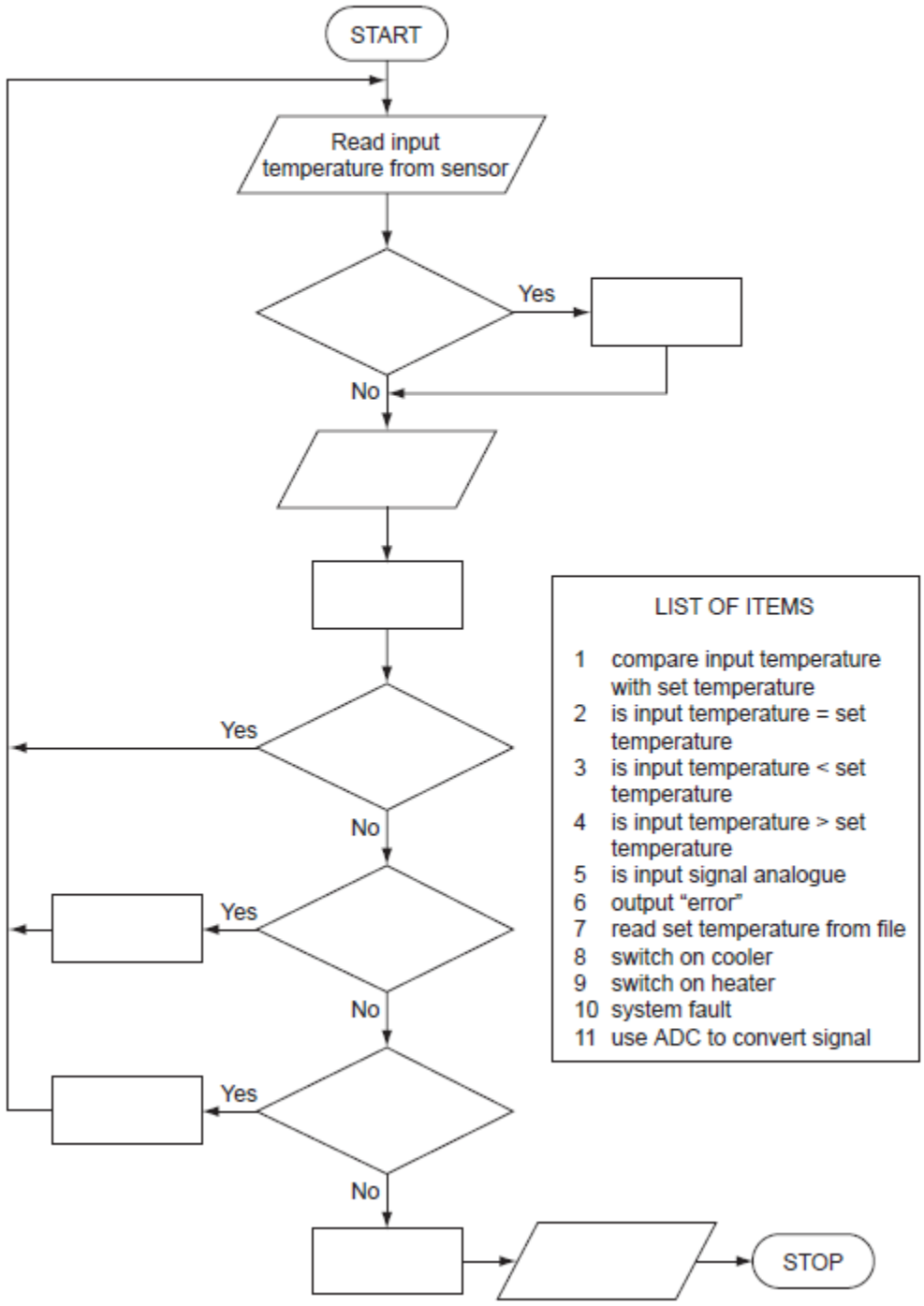

The following flowchart shows how sensors (which can be analogue or digital) and a computer are used to control the temperature of a greenhouse for plants. Complete the flowchart using the items from the list below.

LIST OF ITEMS

1 compare input temperature with set temperature
2 is input temperature = set temperature
3 is input temperature < set temperature
4 is input temperature > set temperature
5 is input signal analogue
6 output "error"
7 read set temperature from file
8 switch on cooler
9 switch on heater
10 system fault
11 use ADC to convert signal

Question 07: Solution

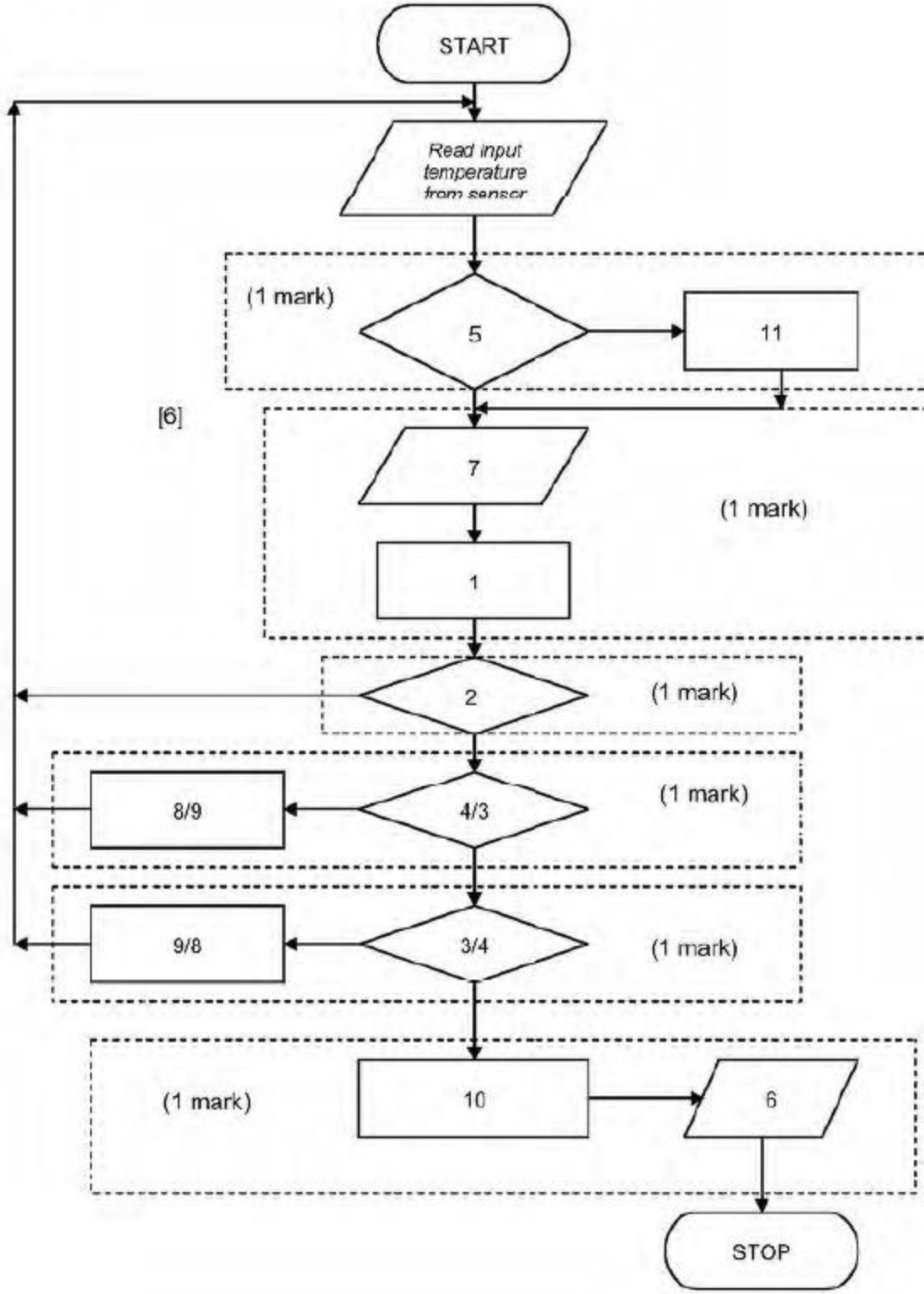

Question 08:

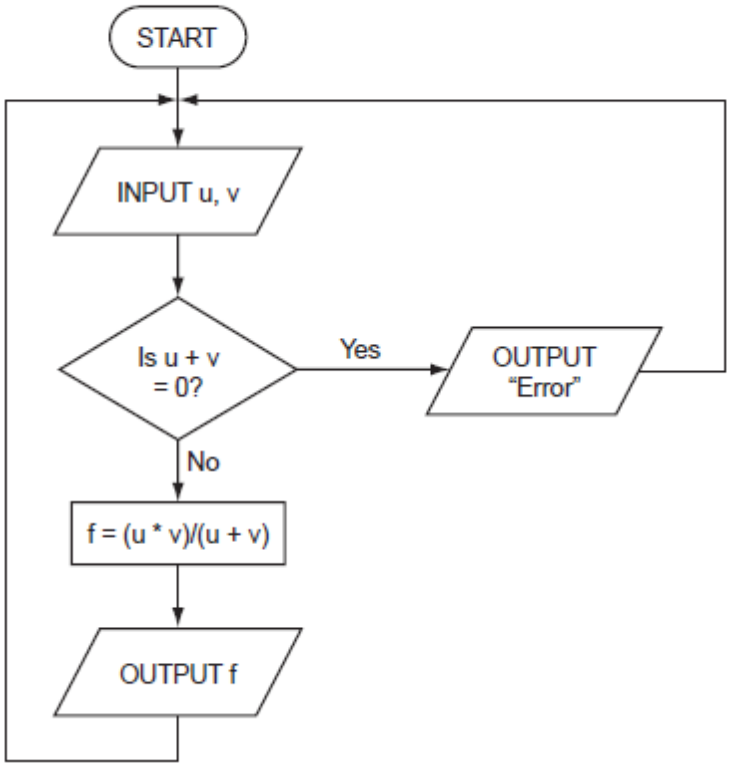

The following flowchart inputs **two** numbers, carries out a calculation and then outputs the result.

Complete the following table for the **three** sets of input data.

INPUT		OUTPUT
u	v	
5	5	
6	-6	
12	4	

Question 08: Solution

2.5
Error
3

Question 09:

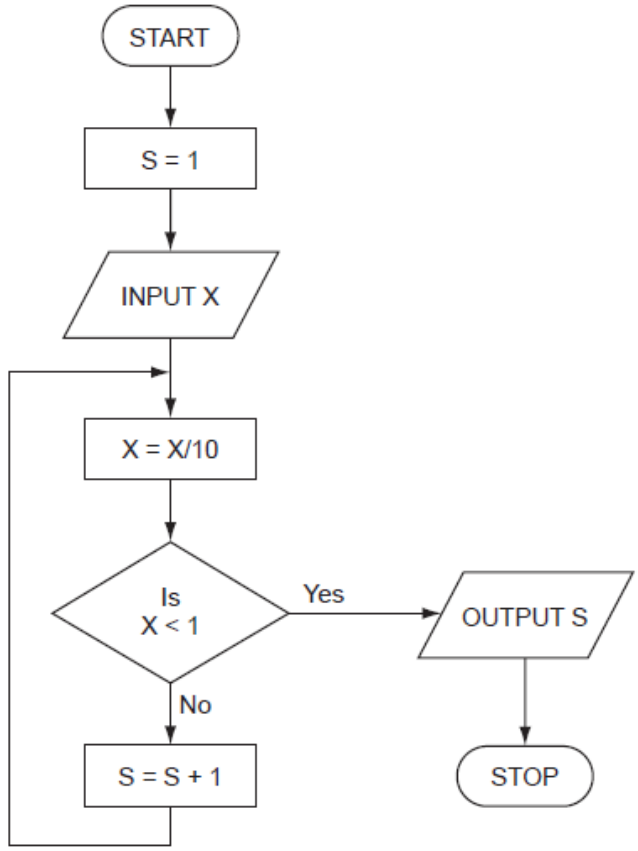

Complete the following table showing the expected output from the flowchart for the **three** sets of input data:

INPUT X	OUTPUT S
48	
9170	
- 800	

Question 09: Solution

2
4
1

Question 10:

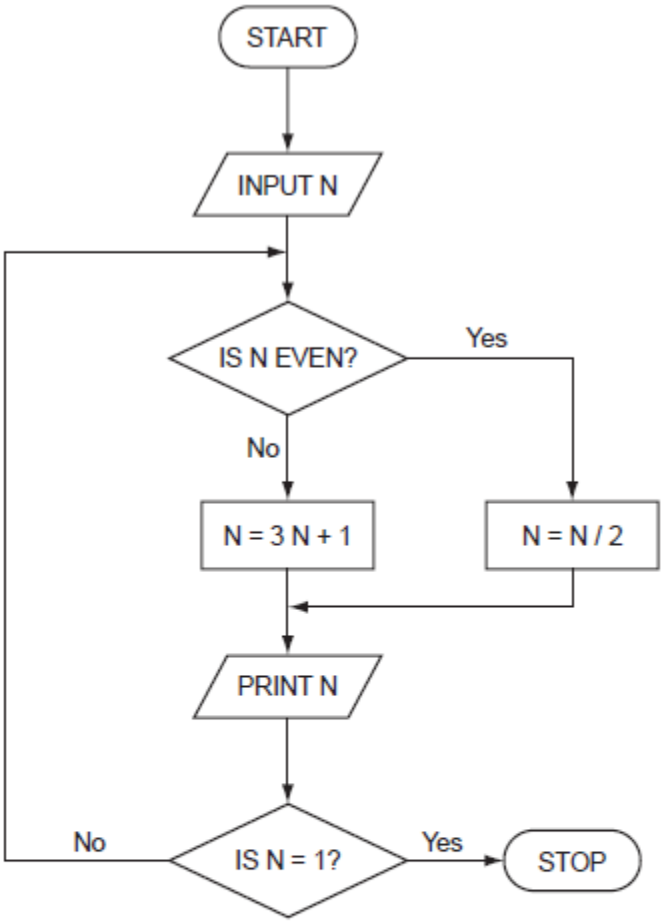

Trace the flow chart using the numbers 2 and 3. Write down each of the values of N in the order that they are printed out.

(a) 2.....

(b) 3.....

.....

(a) 1

(b) 10, 5, — **one** mark

16, 8, 4, 2, 1 — **one** mark